CBSE 2019 Sample Question Paper

PHYSICS

SOLUTION

Section A

1.

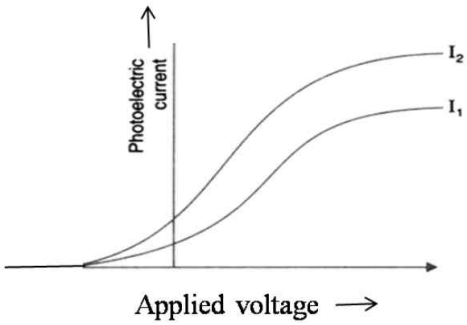

The graph I_2 corresponds to radiation of higher intensity
   [Note: Deduct this ½ mark if the student does not show the two graphs starting from the same point.]
   (Also accept if the student just puts some indicative marks, or words, (like tick, cross, higher intensity) on the graph itself.

2. Electron (No explanation need to be given. If a student only writes the formula for frequency of charged particle (or $v_c \ \alpha \frac{q}{m}$) award ½ mark

3. Daughter nucleus 1 mark

4. Sky wave propagation 1 mark

5.
   (a) Ultra violet rays ½ mark
   (b) Ultra violet rays/Laser ½ mark

MISOSTUDY.COM
The Best Online Coaching for IIT-JEE | NEET Medical | CBSE INQUIRY +91 8929 803 804

Section B

6. Reason for calling IF rays as heat rays 1 mark
   Explanation for transport of momentum 1 mark
   (a) Infrared rays are readily absorbed by the (water) molecules in most of the substances and hence increases their thermal motion. (If the student just writes that "infrared ray produce heating effects", award ½ mark only)
   (b) Electromagnetic waves can set (and sustain) charges in motion. Hence, they are said to transport momentum. (Also accept the following: Electromagnetic waves are known to exert "radiation pressure". This pressure is due to the force associated with rate of change of momentum. Hence, EM waves transport momentum)

7. Formula ½ mark
   Stating that currents are equal ½ mark
   Ratio of powers 1mark 1 mark
   Power = I^2R
   The current, in the two bulbs, is the same as they are connected in series.

$$\therefore \frac{P_1}{P_2} = \frac{I^2R_1}{I^2R_2} = \frac{R_1}{R_2}$$

$$= \frac{1}{2}$$

8. Calculating the energy of the incident photon 1 mark
   Identifying the metals ½ mark
   Reason ½ mark
   The energy of a photon of incident radiation is given by

$$E = \frac{hc}{\lambda}$$

$$\therefore E = \frac{6.63 \times 10^{-34} \times 3 \times 10^{8}}{(412.5 \times 10^{-9}) \times (1.6 \times 10^{-19})} \text{eV}$$

$$\cong 3.01 \text{ eV}$$

   Hence, only Na and K will show photoelectric emission [**Note**: Award this ½ mark even if the student writes the name of only one of these metals] Reason: The energy of the incident photon is more than the work function of only these two metals.

9. Formula for modulation index 1 mark
   Finding the peak value of the modulating signal 1 mark
   We have

$$\mu = \frac{A_m}{A_c}$$

   Here $\mu = 60\% = \frac{3}{5}$

MISOSTUDY.COM
The Best Online Coaching for IIT-JEE | NEET Medical | CBSE INQUIRY +91 8929 803 804

$\therefore\ A_m = \mu A_c = \frac{3}{5} \times 15V$

$= 9V$

10.

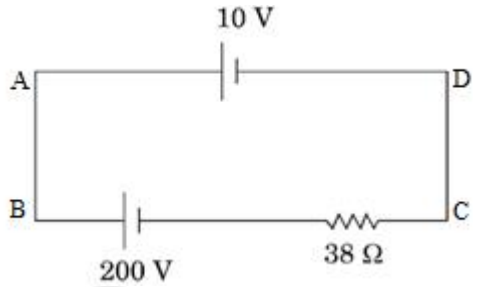

Writing the equation — 1 mark

Finding the current — 1 mark

By Kirchoff's law, we have, for the loop ABCD, +200 – 38i – 10 = 0

$\therefore\ i = \frac{190}{38} A = 5A$

Alternatively :

Finding the Net emf — 1 mark

Stating that $I = \frac{V}{R}$ — ½ mark

Calculating I — ½ mark

The two cells being in 'opposition',

$\therefore$ net emf= (200–10)V = 190 V

Now $I = \frac{V}{R}$

$\therefore\ I = \frac{190\ V}{38\ \Omega} = 5\ A$

[**Note** : Some students may use the formulae $\frac{\varepsilon}{r} = \frac{\varepsilon_1}{r_1} + \frac{\varepsilon_2}{r_2}$, and

$$r = \frac{(r_1 r_2)}{(r_1 + r_2)}$$

For two cells connected in parallel They may then say that r = 0;

ε is indeterminate and hence I is also indeterminate Award full marks(2) to students giving this line of reasoning.]

OR

Stating the formula — 1 mark

Calculating r — 1 mark

We have $r = \left(\frac{l_1}{l_2} - 1\right)R = \left(\frac{l_1 - l_2}{l_2}\right)R$

$\therefore r = \left(\frac{350 - 300}{300}\right) \times 9\Omega$

$= \frac{50}{300} \times 9\Omega = 1.5\Omega$

MISOSTUDY.COM
The Best Online Coaching for IIT-JEE | NEET Medical | CBSE INQUIRY +91 8929 803 804

SECTION C

11.

(i) Expression for Ampere"s circuital law ½ mark
Derivation of magnetic field inside the ring 1 mark

(ii) Identification of the material ½ mark
Drawing the modification of the field pattern 1 mark

(a) From Ampere"s circuital law, we have,

$$\oint \vec{B}.d\vec{l} = \mu_0\mu_r I_{enclosed} \quad ....(i)$$

For the field inside the ring, we can write

$$\oint \vec{B}.d\vec{l} = \oint Bdl = B.2\pi r$$

(r = radius of the ring)

Also, $I_{enclosed} = (2\pi rn)I$ using equation ....(i)

$\therefore\ B.2\pi r = \mu_0\mu_r.(n.2\pi r)I$

$\therefore\ B = \mu_0\mu_r nI$

[Award these $\frac{1}{2} + \frac{1}{2}$ marks even if the result is written without giving the derivation]

(b)

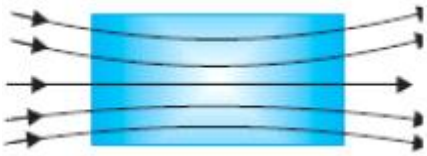

The material is paramagnetic.
The field pattern gets modified as shown in the figure below.

12.

(i) Formula and Calculation of work done in the two cases (1 + 1) marks

(ii) Calculation of torque in case (ii) 1 mark

(a)

Work done = mB(cos θ 1 − cos θ 2)

(i) θ 1 = 600, θ 2 = 900

∴work done = mB(cos600 − cos900)

= mB 12 − 0 = 12 mB

= 12 × 6 × 0.44 J =1.32J

(ii) θ 1 = 600, θ 2 = 1800

∴work done = mB(cos600 − cos1800)

= mB 12 − (−1) = 32 mB

= 32 × 6 × 0.44 J =3.96J [Also accept calculations done through changes in potential energy.]

MISOSTUDY.COM
The Best Online Coaching for IIT-JEE | NEET Medical | CBSE INQUIRY +91 8929 803 804

(b)

Torque = $|\vec{m} \times \vec{B}| = mB\sin\theta$

For θ = 180°, we have

Torque = 6 × 0.44 sin180° = 0

[If the student straight away writes that the torque is zero since magnetic moment and magnetic field are anti parallel in this orientation, award full (1 mark)]

13.

(a) Definition and SI unit of conductivity ½ + ½ marks

(b) Derivation of the expression for conductivity 1 ½ marks

Relation between current density and electric field ½ mark

(i) The conductivity of a material equals the reciprocal of the resistance of its wire of unit length and unit area of cross section.

[Alternatively: The conductivity (σ) of a material is the reciprocal of its resistivity (ρ)]

(Also accept σ = $\frac{1}{\rho}$) Its SI unit is

$\left(\frac{1}{ohm-metre}\right)/ohm^{-1}$ $m^{-1}/(mho\ m^{-1})$/siemen m^{-1}

(ii) The acceleration, $\vec{a} = -\frac{e}{m}\vec{E}$

The average drift velocity, v_d , is given by $v_d = -\frac{eE}{m}\tau$

(τ = average time between collisions/relaxation time)

If n is the number of free electrons per unit volume, the current I is given by

$I = neA|v_d|$

$= \frac{e^2A}{m}\tau n|E|$

But $I = |j|A$ (j = current density)

We, therefore, get

$|j| = \frac{ne^2}{m}\tau|E|$, The term $\frac{ne^2}{m}\tau$ is conductivity. $\therefore\ \sigma = \frac{ne^2\tau}{m} \Rightarrow J = \sigma E$

14.

(a) Finding the resultant force on a charge Q 2 marks

(b) Potential Energy of the system 1 mark

(i) Let us find the force on the charge Q at the point C Force due to the other charge Q

$F_1 = \frac{1}{4\pi\varepsilon_0}\frac{Q^2}{(2\sqrt{2})^2} = \frac{1}{4\pi\varepsilon_0}\left(\frac{Q^2}{2a^2}\right)$(along AC)

Force due to the charge q (at B), F_2

$= \frac{1}{4\pi\varepsilon_0}\frac{qQ}{a^2}$ along BC

MISOSTUDY.COM
The Best Online Coaching for IIT-JEE | NEET Medical | CBSE INQUIRY +91 8929 803 804

Force due to the charge q (at D), $F_3 = \frac{1}{4\pi\varepsilon_0}\frac{qQ}{a^2}$ along DC

Resultant of these two equal forces

$F_{23} = \frac{1}{4\pi\varepsilon_0}\frac{qQ(\sqrt{2})}{a^2}$ (along AC)

∴Net force on charge Q (at point C)

$F = F_1 + F_{23} = \frac{1}{4\pi\varepsilon_0}\frac{Q}{a^2}\left[\frac{Q}{2} + \sqrt{2q}\right]$

This force is directed along AC (For the charge Q, at the point A, the force will have the same magnitude but will be directed along CA)

[Note : Don"t deduct marks if the student does not write the direction of the net force , F]

(ii) Potential energy of the system

$= \frac{1}{4\pi\varepsilon_0}\left[4\frac{qQ}{a} + \frac{q^2}{a\sqrt{2}} + \frac{Q^2}{a\sqrt{2}}\right]$

$= \frac{1}{4\pi\varepsilon_0 a}\left[4qQ + \frac{q^2}{\sqrt{2}} + \frac{Q^2}{\sqrt{2}}\right]$

OR

(a) Finding the magnitude to the resultant force on charge q — 2 marks

(b) Finding the work done — 1 marks

(i) Force on charge q due to the charge-4q

$F_1 = \frac{1}{4\pi\varepsilon_0}\left(\frac{4q^2}{l^2}\right)$, along AB

Force on the charge q, due to the charge 2q

$F_2 = \frac{1}{4\pi\varepsilon_0}\left(\frac{2q^2}{l^2}\right)$, along CA

The forces $F1$ and $F2$ are inclined to each other at an angle of 120°

Hence, resultant electric force on charge q

$F = \sqrt{F_1^2 + F_2^2 + 2F_1F_2\cos\theta}$

$= \sqrt{F_1^2 + F_2^2 + 2F_1F_2\cos 120^\circ}$

$= \left(\frac{1}{4\pi\varepsilon_0}\frac{q^2}{l^2}\right)\sqrt{16 + 4 - 8}$

$= \frac{1}{4\pi\varepsilon_0}\left(\frac{2\sqrt{3}q^2}{l^2}\right)$

∴ Work done $= \frac{10q^2}{4\pi\varepsilon_0 l} = \frac{5q^2}{2\pi\varepsilon_0 l}$

MISOSTUDY.COM
The Best Online Coaching for IIT-JEE | NEET Medical | CBSE INQUIRY +91 8929 803 804

(ii) Net P.E. of the system

$$= \frac{1}{4\pi\varepsilon_0} \cdot \frac{q^2}{l}[-4+2-8]$$

$$= \frac{(-10)}{4\pi\varepsilon_0}\frac{q^2}{l}$$

$$\therefore \text{ Work done } = \frac{10q^2}{4\pi\varepsilon_0 l} = \frac{5q^2}{2\pi\varepsilon_0 l}$$

15. Lens maker"s formula ½ mark
Formula for 'combination of lenses' ½ mark
Obtaining the expression for μ 2 marks
1Let μ l denote the refractive index of the liquid. When the image of the needle coincides with the lens itself ; its distance from the lens, equals the relevant focal length. With liquid layer present, the given set up, is equivalent to a combination of the given (convex) lens and a concave plane / plano concave „liquid lens".

We have $\frac{1}{f} = (\mu - 1)\left(\frac{1}{R_1} - \frac{1}{R_2}\right)$

and $\frac{1}{f} = \left(\frac{1}{f_1} - \frac{1}{f_2}\right)$

as per the given data, we then have

$$\frac{1}{f_2} = \frac{1}{y} = (1.5-1)\left(\frac{1}{R} - \frac{1}{(-R)}\right) = \frac{1}{R}$$

$$\therefore \frac{1}{x} = (\mu_l - 1)\left(-\frac{1}{R}\right) + \frac{1}{y} = \frac{-\mu_l}{y} + \frac{2}{y}$$

$$\therefore \frac{\mu_l}{y} = \frac{2}{y} - \frac{1}{x} = \left(\frac{2x-y}{xy}\right)$$

or $\mu_l = \left(\frac{2x-y}{x}\right)$

16.

(a)

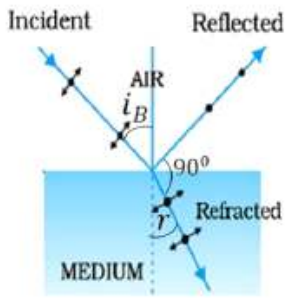

Diagram ½ mark
Polarisation by reflection 1 mark

(b) Justification 1 mark
Writing yes/no ½ mark

(i) The diagram, showing polarisation by reflection is as shown.
[Here the reflected and refracted rays are at right angle to each other.]

MISOSTUDY.COM
The Best Online Coaching for IIT-JEE | NEET Medical | CBSE INQUIRY +91 8929 803 804

$\therefore\ r = \left(\frac{\pi}{2} - i_B\right)$

$\therefore\ \mu = \left(\frac{\sin i_B}{\sin r} = \tan i_B\right)$

Thus light gets totally polarised by reflection when it is incident at an angle i_B (Brewster"s angle), where $i_B = \tan^{-1}\mu$

(ii)

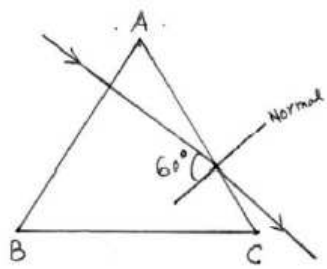

The angle of incidence, of the ray, on striking the face AC is I = 60°(as from figure) Also, relative refractive index of glass, with respect to the surrounding water, is $\mu_r = \frac{3/2}{4/3} = \frac{9}{8}$

Also sin i = sin 60° = $\frac{\sqrt{3}}{2} = \frac{1.732}{2}$ = 0.866 For total internal reflection, the required critical angle, in this case, is given by

sin $i_c = \frac{1}{\mu} = \frac{8}{9} \simeq 0.89$

$\therefore\ i < Ic$

Hence the ray would not suffer total internal reflection on striking the face AC [The student may just write the two conditions needed for total internal reflection without analysis of the given case. The student may be awarded (½ + ½) mark in such a case.]

17.

(a) Statement of Bohr"s postulate — 1 mark
Explanation in terms of de Broglie hypothesis — ½ mark

(b) Finding the energy in the n = 4 level — 1 mark
Estimating the frequency of the photon — ½ mark

(i) Bohr"s postulate, for stable orbits, states
"The electron, in an atom, revolves around the nucleus only in those orbits for which its angular momentum is an integral multiple of $\frac{h}{2\pi}$ (h = Planck"s constant)."

[Also accept $mvr = n.\frac{h}{2\pi}$ (n = 1,2,3,…….) As per de Broglie"s hypothesis

$\lambda = \frac{h}{p} = \frac{h}{mv}$

For a stable orbit, we must have circumference of the orbit = $n\lambda$ (n =1,2,3,…….)

$\therefore\ 2\pi r = n.mv$

MISOSTUDY.COM
The Best Online Coaching for IIT-JEE | NEET Medical | CBSE INQUIRY +91 8929 803 804

or $mvr = \frac{nh}{2\pi}$

Thus de –Broglie showed that formation of stationary pattern for intergral „n" gives rise to stability of the atom.

This is nothing but the Bohr"s postulate

(ii) Energy in the $n = 4$ level $= \left(-\frac{E_0}{16}\right) - (-E_0)$

$= \frac{-1+16}{16}$

$= \frac{15}{16}E_0$

$= \frac{15}{16} \times 13.6 \times 1.6 \times 10^{-19}$ J

Let the frequency of the photon be v, we have

$hv = \frac{15}{16} \times 13.6 \times 1.6 \times 10^{-19}$

$\therefore \quad v = \frac{15 \times 13.6 \times 1.6 \times 10^{-19}}{16 \times 6.63 \times 10^{-34}}$ Hz

$\simeq 3.1 \times 10^{15}$ Hz

(Also accept 3×10^{15} Hz)

18.

(a) Finding the (modified) ratio of the maximum and minimum intensities — 2 marks

(b) Fringes obtained with white light — 1 mark

(i) After the introduction of the glass sheet (say, on the second slit), we have

$\frac{I_2}{I_1} = 50\% = \frac{1}{2}$

$\therefore$ Ratio of the amplitudes

$= \frac{a_2}{a_1} = \sqrt{\frac{1}{2}} = \frac{1}{\sqrt{2}}$

Hence $\frac{I_{max}}{I_{min}} = \left(\frac{a_1 + a_2}{a_1 - a_2}\right)^2$

$= \left(\frac{1 + \frac{1}{\sqrt{2}}}{1 - \frac{1}{\sqrt{2}}}\right)^2$

$= \left(\frac{\sqrt{2}+1}{\sqrt{2}-1}\right)^2$

$(\simeq 34)$

MISOSTUDY.COM
The Best Online Coaching for IIT-JEE | NEET Medical | CBSE INQUIRY +91 8929 803 804

(ii) The central fringe remains white.
No clear fringe pattern is seen after a few (coloured) fringes on either side of the central fringe. [Note : For part (a) of this question, The student may]

- Just draw the diagram for the Young"s double slit experiment.

or

- Just state that the introduction of the glass sheet would introduce an additional phase difference and the position of the central fringe would shift. For all such answers, the student may be awarded the full (2) marks for this part of this question.]

19.

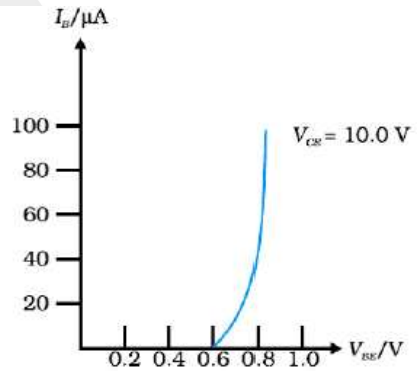

Input and Output characteristics Determination of 1+1marks
(a)

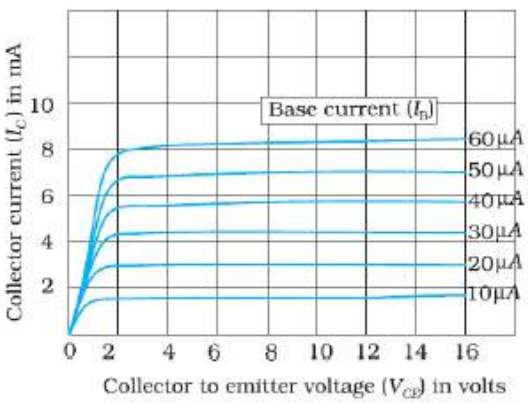

Input resistance ½ mark
(b) Current amplification factor ½ mark

The input and output characteristics, of a *n-p-n* transistor, in its CE configuration, are as shown.

Input resistance

$$r_i = \left(\frac{\triangle V_{BE}}{\triangle I_B}\right)_{V_{CE}}$$

The relevant values can be read from the input characteristics. Current amplification factor

$$\beta = \left(\frac{\triangle I_C}{\triangle I_B}\right)$$

The relevant values can be read from the output characteristics, corresponding to a given value of V_{CE}.

MISOSTUDY.COM
The Best Online Coaching for IIT-JEE | NEET Medical | CBSE INQUIRY +91 8929 803 804

20.

(a) Stating the three reasons ½ + ½ + ½ mark

(b) Graphical representation of the audio signal, carrier wave and the amplitude modulated wave ½ + ½ + ½ mark

(i) The required three reasons are :

- A reasonable length of the transmission antenna.
- Increase in effective power radiated by the antenna.
- Reduction in the possibility of „mix-up" of different signals.

(ii)

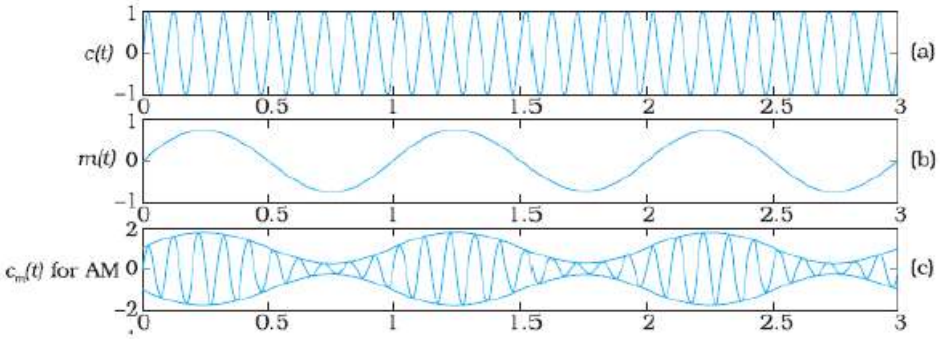

The required graphical representation is as shown below

21.

(a) Drawing the plot 1 mark

Explaining the process of Nuclear fission and Nuclear fusion ½ + ½ marks

(b) Finding the required time 1 mark

(i)

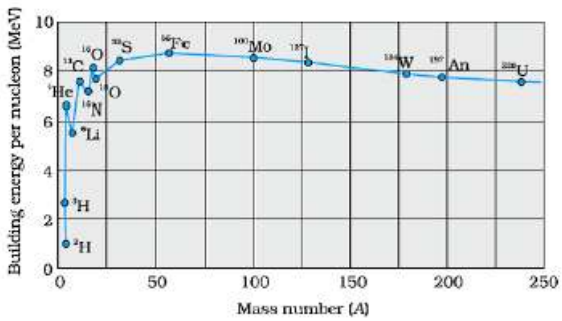

The plot of (B.E / nucleon) verses mass number is as shown.

[Note : Also accept the diagram that just shows the general shape of the graph.]

From the plot we note that

- During nuclear fission
  A heavy nucleus in the larger mass region (A > 200) breaks into two middle level nuclei, resulting in an increase in B.E/ nucleon. This results in a release of energy.
- During nuclear fusion
  Light nuclei in the lower mass region (A < 20) fuse to form a nucleus having higher B.E / nucleon. Hence Energy gets released.

[Alternatively: As per the plot: During nuclear fission as well as nuclear fusion, the final value of B.E/ nucleon is more than its initial value. Hence energy gets released in both these processes.]

MISOSTUDY.COM
The Best Online Coaching for IIT-JEE | NEET Medical | CBSE INQUIRY +91 8929 803 804

(ii) We have

$$3.125\% = \frac{3.125}{100} = \frac{1}{32} = \frac{1}{2^5}$$

Half life = 10 years

∴ Required time = 5*x* 10 years

= 50 Years

22.

(a) Drawing the labeled circuit diagram — 1 mark

Explanation of working — 1 mark

(b) Circuit Symbol and Truth table of NAND gate — ½ + ½ marks

(i)

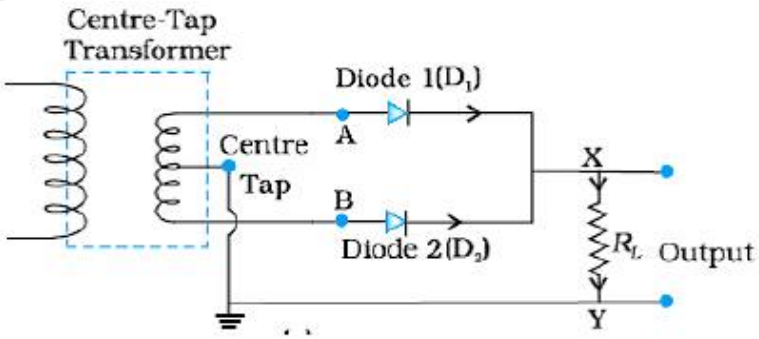

The labeled circuit diagram, for the required circuit is as shown.

The working of this circuit is as follows :

- During one half cycle(of the input ac) diode D_1 alone gets forward biased and conducts. During the other half cycle, it is diode D_2 (alone) that conducts.
- Because of the use of the center tapped transformer the current though the load flows in the same direction in both the half cycles.
  Hence we get a unidirectional/ direct current through the load, when the input is alternating current.

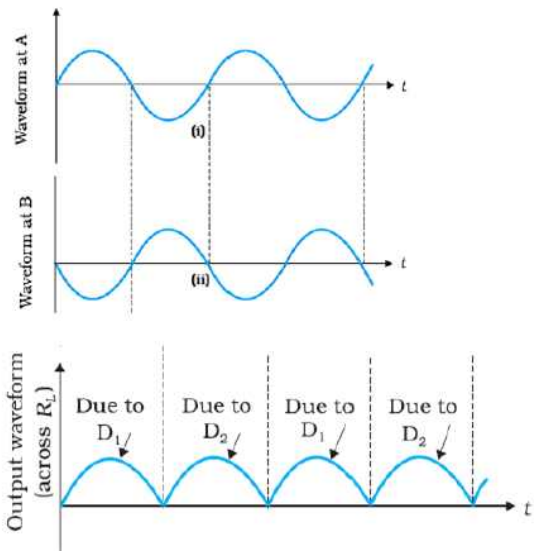

[Alternatively: The student may just use the following diagrams to explain the working.]

MISOSTUDY.COM
The Best Online Coaching for IIT-JEE | NEET Medical | CBSE INQUIRY +91 8929 803 804

(ii)

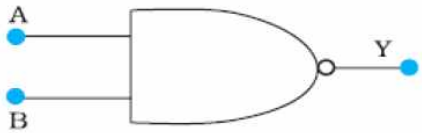

The circuit symbol, and the truth table, for the NAND gate, are given below.

Input		Output
A	B	Y
0	0	1
0	1	1
1	0	1
1	1	0

SECTION D

23.

(a) Name of device ½ mark
One cause for power dissipation ½ mark

(b) Reduction of power loss in long distance transmission 1 mark
Two values each displayed by teacher and Geeta (½ x 4=2)marks

(i) Transformer
Cause of power dissipation
- Joule heating in the windings.
- Leakage of magnetic flux between the coils.
- Production of eddy currents in the core.
- Energy loss due to hysteresis.

[Any one / any other correct reason of power loss]

(ii) AC voltage can be stepped up to high value, which reduces the current in the line during transmission, hence the power loss(I^2R) is reduced considerably while such stepping up is not possible for direct current.
[Also accept if the student explains this through a relevant example.]

(iii) Teacher : Concerned, caring, ready to share knowledge.
Geeta : Inquisitive, scientific temper, Good listener, keen learner (any other two values for the teacher and Geeta)

SECTION E

24.

(a) Ray diagram to show the required image formation 1 mark

(b) Derivation of mirror formula 2 ½ marks
Expression for linear magnification ½ mark

(c) Two advantages of a reflecting telescope over a refracting telescope ½+½ marks

MISOSTUDY.COM
The Best Online Coaching for IIT-JEE | NEET Medical | CBSE INQUIRY +91 8929 803 804

(i)

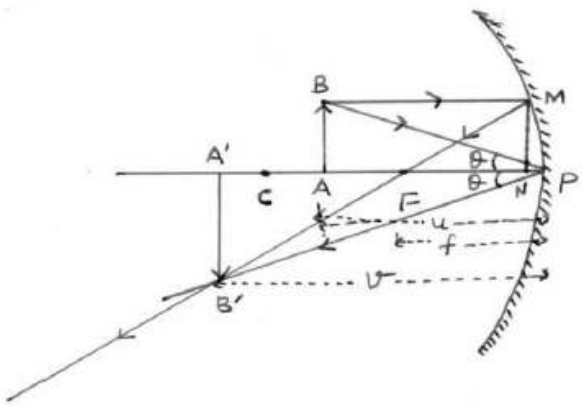

(ii) In the above figure Δ BAP and ΔB'A'P are similar

$$\Rightarrow \frac{BA}{B'A'} = \frac{PA}{PA'} \qquad \text{(i)}$$

Similarly, Δ MNF and ΔB'A'F are similar

$$\Rightarrow \frac{MN}{B'A'} = \frac{NF}{FA'} \qquad \text{(ii)}$$

As MN = BA

NF ≈ PF

FA' = PA' – PF

∴ equation (ii) takes the following form

$$\frac{BA}{B'A'} = \frac{PF}{PA'-PF} \qquad \text{(iii)}$$

Using equation (i) and (iii)

$$\frac{PA}{PA'} = \frac{PF}{PA'-PF}$$

For the given figure, as per the sign convention,

PA = −u

PA' = $-v$

PF = −f

$$\Rightarrow \frac{-u}{-v} = \frac{-f}{-v-(-f)}$$

$$\frac{u}{v} = \frac{f}{v-f}$$

$uv-uf = vf$

Dividing each term by uvf, we get

$$\frac{1}{f} - \frac{1}{v} = \frac{1}{u}$$

$$\Rightarrow \frac{1}{f} = \frac{1}{v} + \frac{1}{v}$$

Linear magnification = $-\frac{v}{u}$, (alternatively m = $\frac{h_i}{h_o}$)

MISOSTUDY.COM
The Best Online Coaching for IIT-JEE | NEET Medical | CBSE INQUIRY +91 8929 803 804

(iii) Advantages of reflecting telescope over refracting telescope
- Mechanical support is easier
- Magnifying power is large
- Resolving power is large
- Spherical aberration is reduced
- Free from chromatic aberration (any two)

OR

(a) Definition of wave front — ½ mark
Verification of laws of reflection — 2 marks

(b) Explanation of the effect on the size and intensity of central maxima — 1+1 marks

(c) Explanation of the bright spot in the shadow of the obstacle — ½ mark

(i)

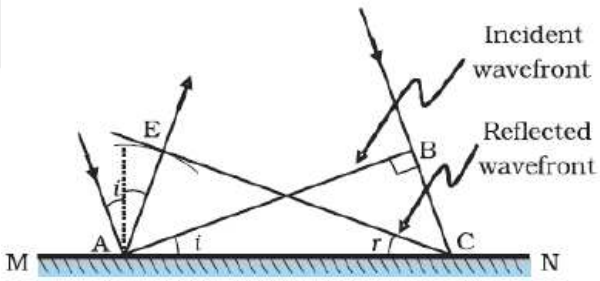

The wave front may be defined as a surface of constant phase. (Alternatively: The wave front is the locii of all points that are in the same phase)

Let speed of the wave in the medium be 'v'
Let the time taken by the wave front, to advance from point B to point C is 'τ'
Hence BC = $v\tau$
Let CE represent the reflected wave front
Distance AE = $v\tau = BC$
$\Delta\ AEC$ and $\Delta\ ABC$ are congruent
$\therefore\ \angle BAC = \angle ECA$
$\Rightarrow \angle i = \angle r$

(ii) Size of central maxima reduces to half,
($\because$ Size of central maxima = $\frac{2\lambda D}{a}$)
Intensity increases.
This is because the amount of light, entering the slit, has increased and the area, over which it falls, decreases.
(Also accept if the student just writes that the intensity becomes four fold)

(iii) This is because of diffraction of light.
[Alternatively: Light gets diffracted by the tiny circular obstacle and reaches the centre of the shadow of the obstacle.]
[Alternatively: There is a maxima, at the centre of the obstacle, in the diffraction pattern produced by it.]

MISOSTUDY.COM
The Best Online Coaching for IIT-JEE | NEET Medical | CBSE INQUIRY +91 8929 803 804

25.

(a) Definition of electric flux — 1 mark
Stating scalar/ vector — ½ mark
Gauss"s Theorem — ½ mark
Derivation of the expression for electric flux — 1 marks

(b) Explanation of change in electric flux — 2 marks

(i) Electric flux through a given surface is defined as the dot product of electric field and area vector over that surface.

Alternatively $\phi = \int_S \vec{E}.\vec{ds}$

Also accept Electric flux, through a surface equals the surface integral of the electric field over that surface. It is a scalar quantity

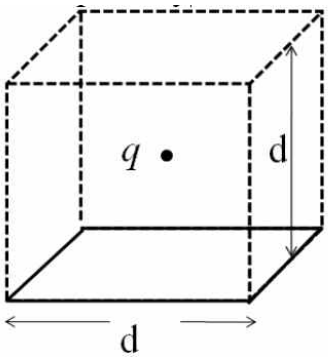

1Constructing a cube of side 'd' so that charge 'q' gets placed within of this cube (Gaussian surface)

According to Gauss 's law the Electric flux $\phi = \frac{charge\ enclosed}{\varepsilon_0} = \frac{q}{\varepsilon_0}$

This is the total flux through all the six faces of the cube.

Hence electric flux through the square $\frac{1}{6} \times \frac{q}{\varepsilon_0} = \frac{q}{6\varepsilon_0}$

(ii) If the charge is moved to a distance d and the side of the square is doubled the cube will be constructed to have a side 2d but the total charge enclosed in it will remain the same. Hence the total flux through the cube and therefore the flux through the square will remain the same as before.

[Deduct 1 mark if the student just writes No change /not affected without giving any explanation.]

OR

(a) Derivation of the expression for electric field $\vec{E}$ — 3 marks

(b) Graph to show the required variation of the electric field — 1 mark

(c) Calculation of work done — 1 mark

MISOSTUDY.COM
The Best Online Coaching for IIT-JEE | NEET Medical | CBSE INQUIRY +91 8929 803 804

(i)

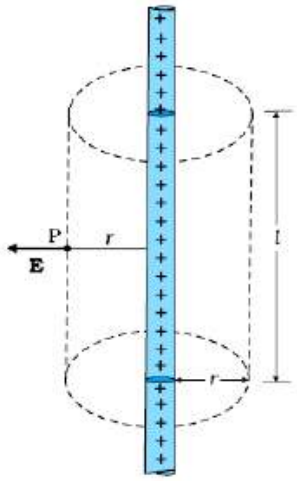

To calculate the electric field, imagine a cylindrical Gaussian surface, since the field is everywhere radial, flux through two ends of the cylindrical Gaussian surface is zero.

At cylindrical part of the surface electric field E is normal to the surface at every point and its magnitude is constant. Therefore flux through the Gaussian surface.

= Flux through the curved cylindrical part of the surface.

$= E \times 2\pi rl$ ...(i)

Applying Gauss"s Law

Flux $\phi = \dfrac{q_{enclosed}}{\varepsilon_0}$

Total charge enclosed

Linear charge density × l

$= \lambda l$

$\therefore \quad \phi = \dfrac{\lambda L}{\varepsilon_0}$ ....(ii)

Using Equations (i) & (ii)

$E \times 2\pi r l = \dfrac{\lambda l}{\varepsilon_0}$

$\Rightarrow E = \dfrac{\lambda}{2\pi\varepsilon_0 r}$

In vector notation

$\vec{E} = \dfrac{\lambda}{2\pi\varepsilon_0 r}\hat{n}$

(where $\hat{n}$ is a unit vector normal to the line charge)

MISOSTUDY.COM
The Best Online Coaching for IIT-JEE | NEET Medical | CBSE INQUIRY +91 8929 803 804

(ii)

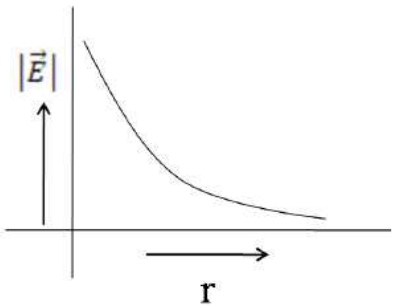

The required graph is as shown :

Work done in moving the charge „q". Through a small displacement 'dr'

$dW = \vec{F}.\vec{dr}$

$dW = q\vec{E}.\vec{dr}$

$= qEdrcos0$

$$dW = q \times \frac{\lambda}{2\pi\varepsilon_0 r} dr$$

Work done in moving the given charge from r_1 to $r_2 (r_2 > r_1)$

$$W = \int_{r_1}^{r_2} dW \int = \int_{r_1}^{r_2} \frac{\lambda q dr}{2\pi\varepsilon_0 r}$$

$$W = \frac{\lambda q}{2\pi\varepsilon_0}\left[\log_e r_2 - \log_e r_1\right]$$

$$W = \frac{\lambda q}{2\pi\varepsilon_0}\left[\log_e \frac{r_2}{r_1}\right]$$

26.

(a) Principle of ac generator ½ mark
working ½ mark
Labeled diagram 1 mark
Derivation of the expression for induced emf 1 ½ mark

(b) Calculation of potential difference 1 ½ mark

(i)

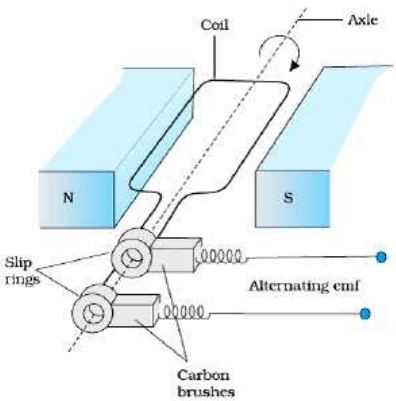

The AC Generator works on the principle of electromagnetic induction. when the magnetic flux through a coil changes, an emf is induced in it. As the coil rotates in magnetic field the effective area of the loop, (i.e. A cosθ) exposed to the magnetic field keeps on changing, hence magnetic flux changes and an emf is induced.

MISOSTUDY.COM
The Best Online Coaching for IIT-JEE | NEET Medical | CBSE INQUIRY +91 8929 803 804

When a coil is rotated with a constant angular speed 'ω', the angle 'θ' between the magnetic field vector $\vec{B}$ and the area vector $\vec{A}$, of the coil at any instant 't' equals ωt; (assuming $\theta = 0°$ at $t = 0$) As a result, the effective area of the coil exposed to the magnetic field changes with time; The flux at any instant 't' is given by

$\phi_B = NBA \cos\theta = NBA \cos \omega t$

$\therefore$ The induced emf $e = -N\frac{d\phi}{dt}$

$= -NBA\frac{d\phi}{dt}(\cos\omega t)$

$e = NBA\omega \sin \omega t$

(ii) Potential difference developed between the ends of the wings 'e' = $Bl\,v$

Given Velocity v = 900km/hour

= 250m/s

Wing span (l) = 20 m

Vertical component of Earth's magnetic field

$B_V = B_H \tan \delta$

$= 5\times10^{-4}$ (tan30°) tesla

$\therefore$ Potential difference

$= 5\times10^{-4}$ (tan30°) × 20 × 250

$= \frac{5 \times 20 \times 250 \times 10^{-4}}{\sqrt{3}} V$

= 1.44 volt

OR

(a)	Identification of the device X	½ Mark
	Expression for reactance	½ Mark
(b)	Graphs of voltage and current with time	1+1 Mark
(c)	Variation of reactance with frequency	½ Mark
	(Graphical variation)	½ Mark
(d)	Phasor Diagram	1 Mark

(i) X : capacitor

Reactance $X_c = \frac{1}{\omega C} = \frac{1}{2\pi v C}$

(ii)

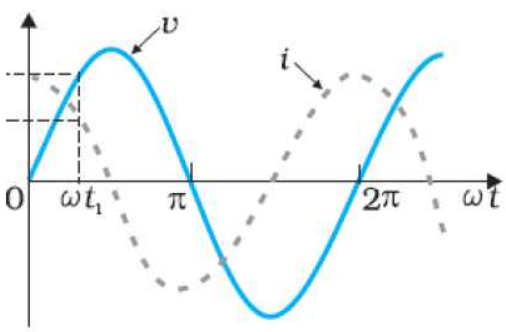

MISOSTUDY.COM
The Best Online Coaching for IIT-JEE | NEET Medical | CBSE INQUIRY +91 8929 803 804

(iii)

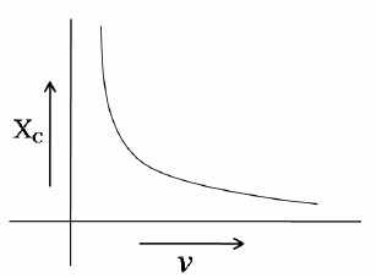

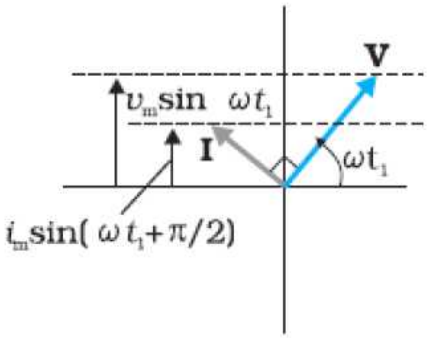

Reactance of the capacitor varies in inverse proportion to the frequency i.e., $X_c \propto \frac{1}{v}$

MISOSTUDY.COM
The Best Online Coaching for IIT-JEE | NEET Medical | CBSE INQUIRY +91 8929 803 804